Name _____

Practice **12-3**

Perimeter

Find the perimeter of each figure.

1.

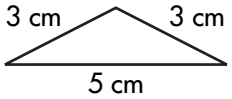

11 cm

2.

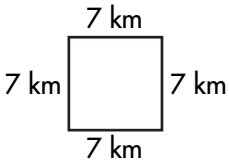

28 km

3.

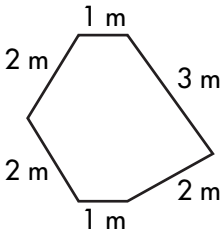

11 m

4.

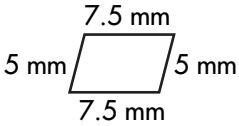

25 mm

5. Number Sense What is the perimeter of a square if one of the sides is 3 mi? **12 mi**

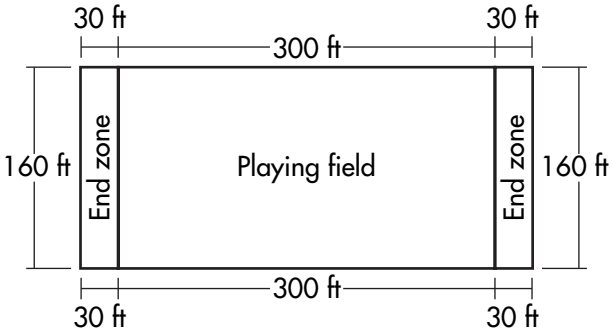

Use the dimensions of the football field shown at the right for **6** and **7**.

6. What is the perimeter of the entire football field including the end zones?

1,040 ft

7. What is the perimeter of each end zone?

380 ft

8.

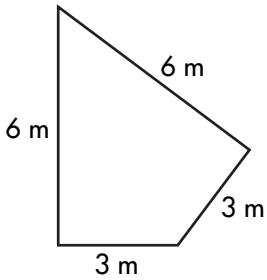

What is the perimeter of this figure?

(A) 18 m **C** 12 m

B 15 ft **D** 10 ft

9. Explain It A rectangle has a perimeter of 12 m. If each side is a whole number of meters, what are the possible dimensions for the length and width? List them and explain your answer.

1 and 5, 2 and 4, 3 and 3, 4 and 2, 5 and 1. If the perimeter is 12 m, the length and width must add up to 6 m.

© Pearson Education, Inc. 5